Filling in Venn Diagrams from a Table

Name:

Solve each problem.

1)

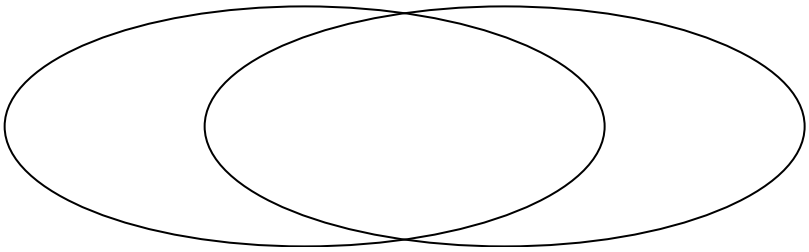

The table below shows the physical traits of different students. Use the chart to fill in the Venn Diagram.

	Lisa	Ned	Zoe	Vicky	Wendy	Adam
Pet	Cat	Cat	Dog	Cat	Dog	Cat
Hair Color	Red	Blonde	Blonde	Red	Blonde	Red

Cat **Blonde Hair**

2)

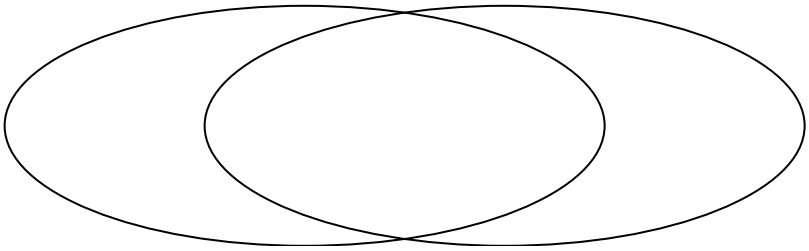

The table below shows the description of several super heroes. Use the chart to fill in the Venn Diagram.

	Sunspot	Citadel	Nightwave	Moon Shadow	Karma	Protector
Has Sidekick	No	Yes	Yes	No	Yes	Yes
Wears Mask	Yes	No	Yes	Yes	No	No

Has Sidekick **Wears Mask**

3)

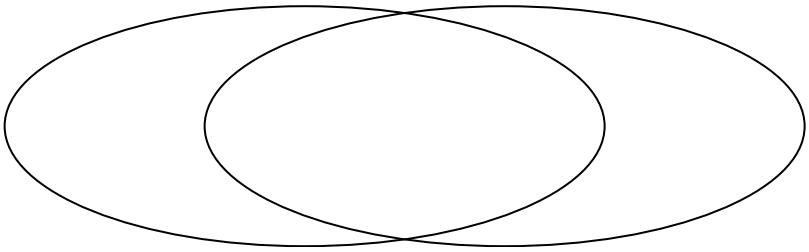

The table below shows the information on several pizza places. Use the chart to fill in the Venn Diagram.

	Za Pizza	Italy's Best	Pizza Bros	Luigi's Pizza	John's Pizza	Oven Baked
Price	Expensive	Expensive	Expensive	Cheap	Expensive	Cheap
Delivery	Free	Free	Pay	Free	Pay	Free

Expensive **Free Delivery**

Solve each problem.

1)

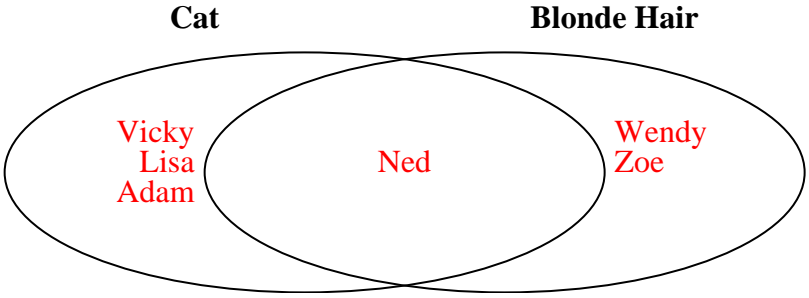

The table below shows the physical traits of different students. Use the chart to fill in the Venn Diagram.

	Lisa	Ned	Zoe	Vicky	Wendy	Adam
Pet	Cat	Cat	Dog	Cat	Dog	Cat
Hair Color	Red	Blonde	Blonde	Red	Blonde	Red

2)

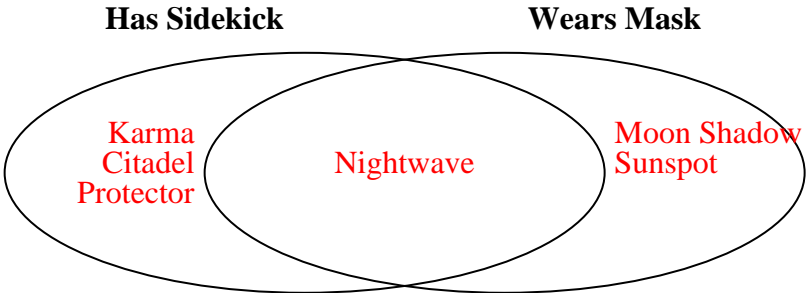

The table below shows the description of several super heroes. Use the chart to fill in the Venn Diagram.

	Sunspot	Citadel	Nightwave	Moon Shadow	Karma	Protector
Has Sidekick	No	Yes	Yes	No	Yes	Yes
Wears Mask	Yes	No	Yes	Yes	No	No

3)

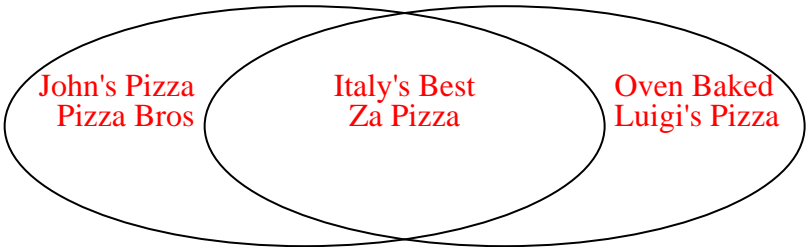

The table below shows the information on several pizza places. Use the chart to fill in the Venn Diagram.

	Za Pizza	Italy's Best	Pizza Bros	Luigi's Pizza	John's Pizza	Oven Baked
Price	Expensive	Expensive	Expensive	Cheap	Expensive	Cheap
Delivery	Free	Free	Pay	Free	Pay	Free